COLOCA UNA X DONDE CORRESPONDA

	Dureza	Transparencia	Fragilidad	Resistencia	Flexibilidad	Elasticidad
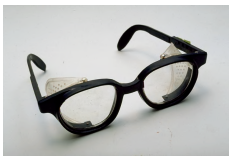						
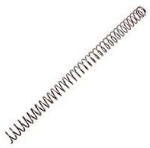						
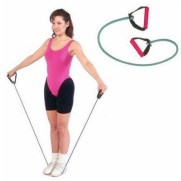						
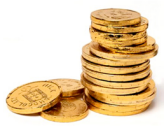						
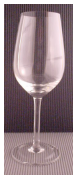						
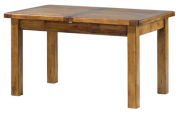						
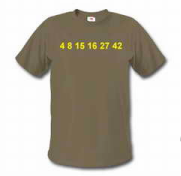						
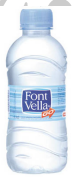						
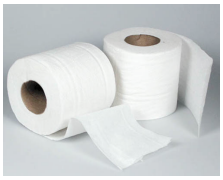						

didactilandiaPT